上からみた図形　1

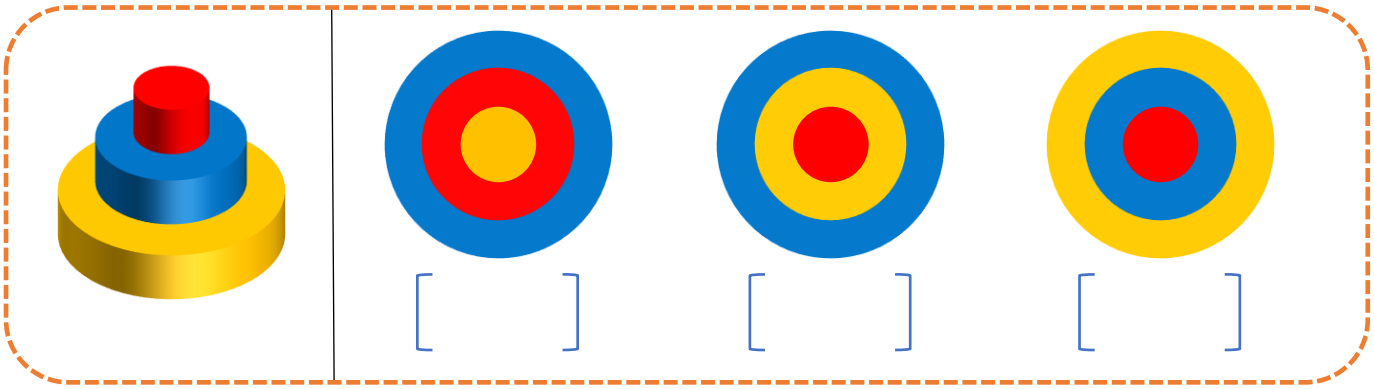

左の図形を　上からみたものはどれかな？　[　]に〇をつけましょう。

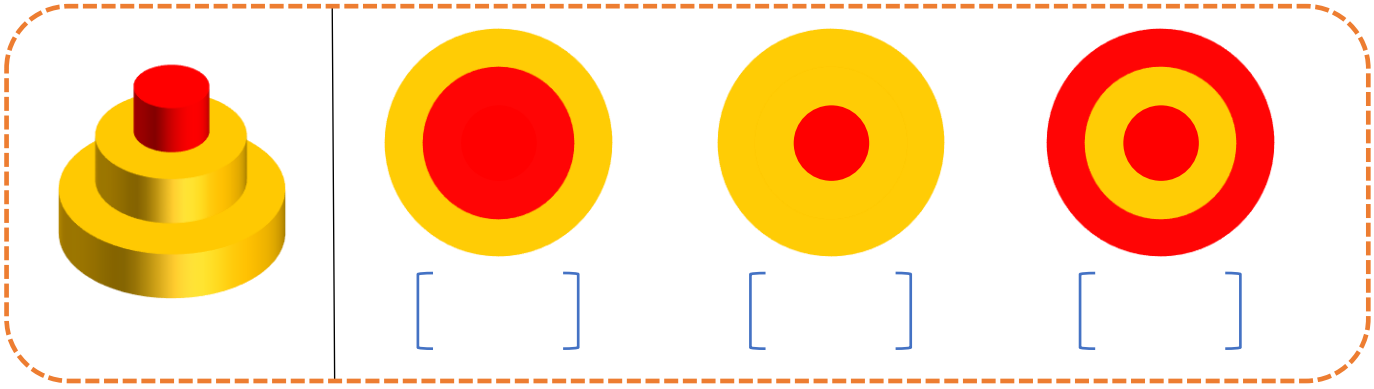

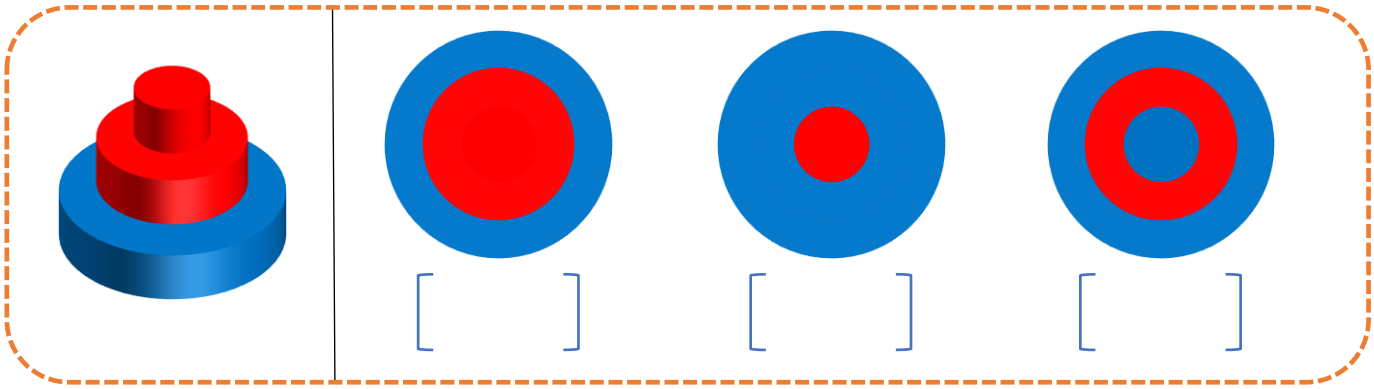

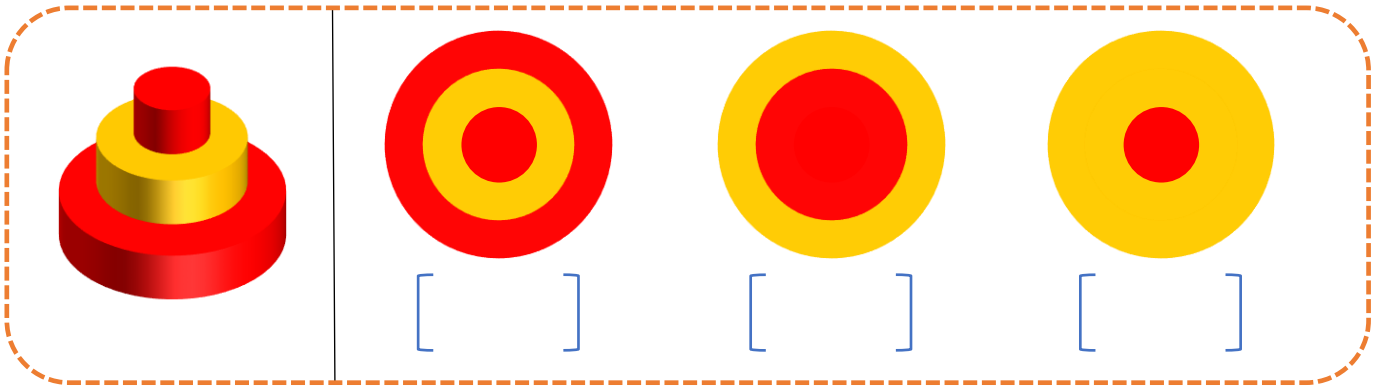