上からみた図形　3

左の図形を　上からみたものはどれかな？　[　]に〇をつけましょう。

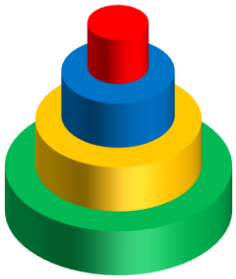

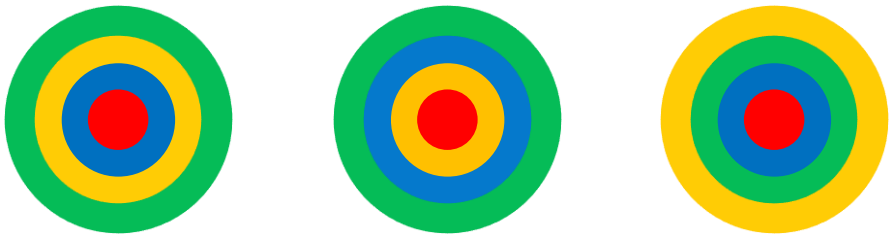

[　　]　[　　]　[　　]

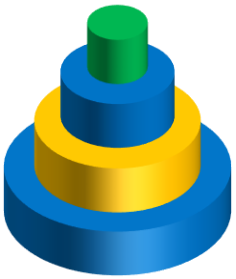

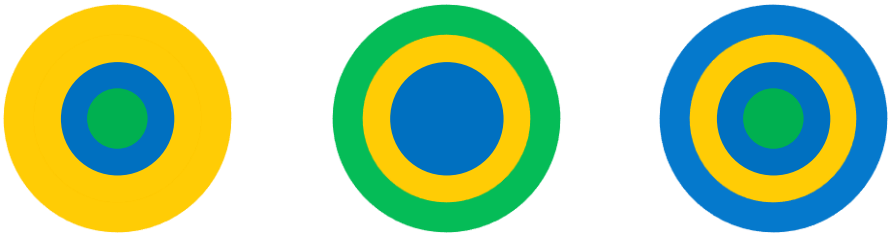

[　　]　[　　]　[　　]

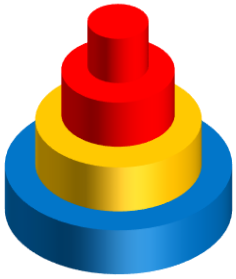

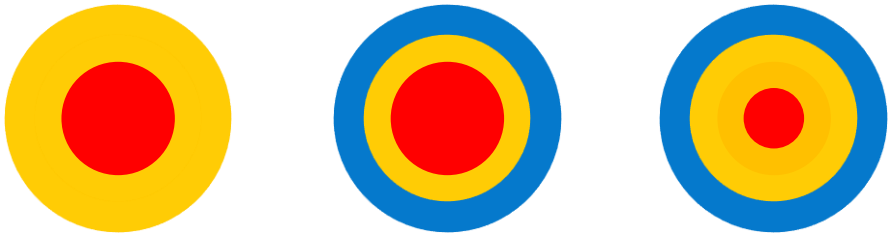

[　　]　[　　]　[　　]

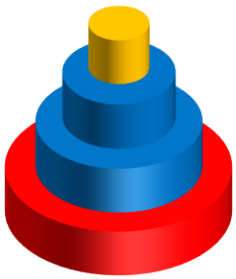

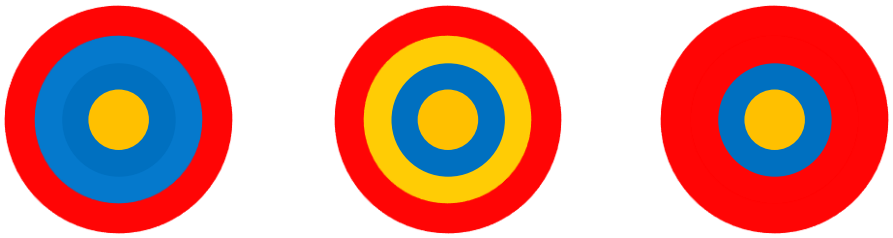

[　　]　[　　]　[　　]