イラストたし算　3

▶各イラストの値段表を見て、各四角の中のイラストの合計金額を書きましょう。

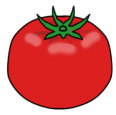	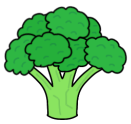	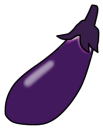	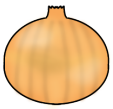	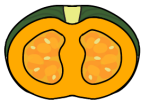	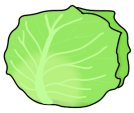	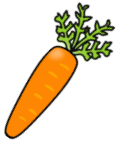	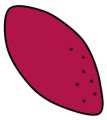
90円	170円	110円	50円	160円	190円	40円	210円

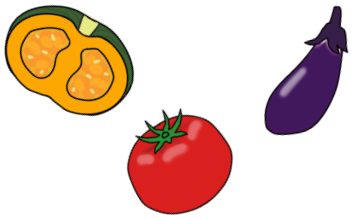

円

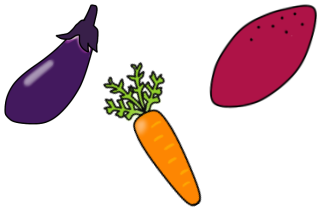

円

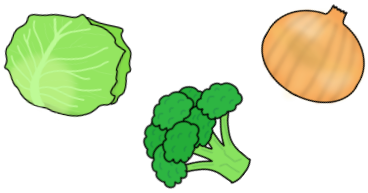

円

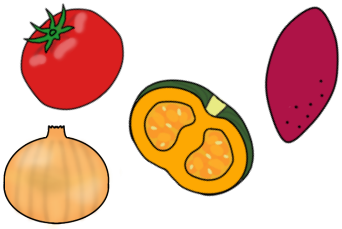

円

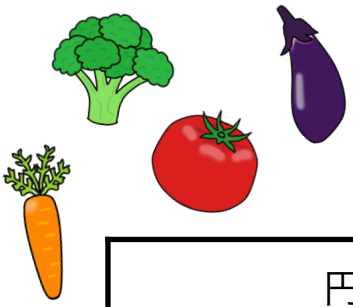

円

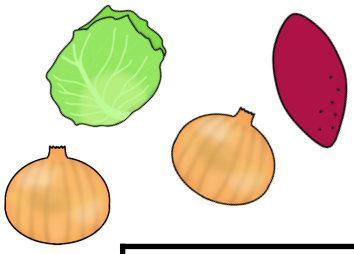

円

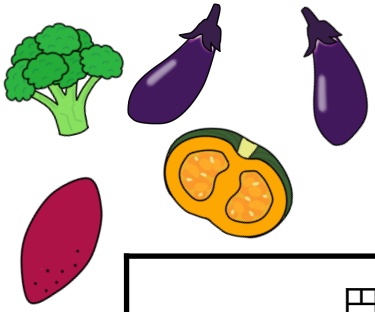

円

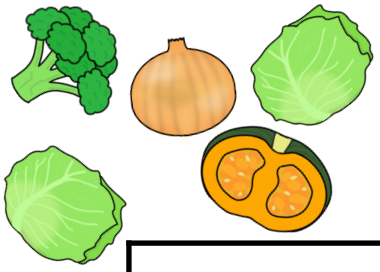

円

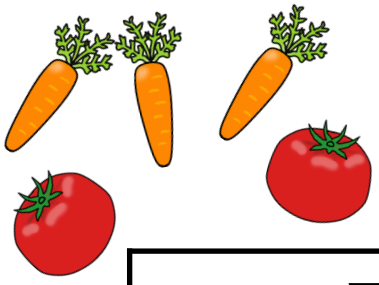

円

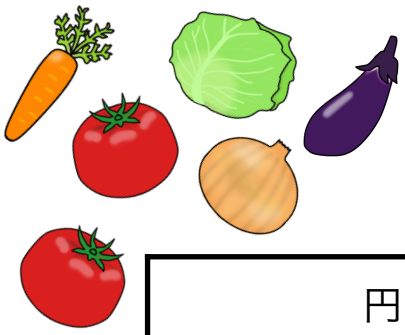

円

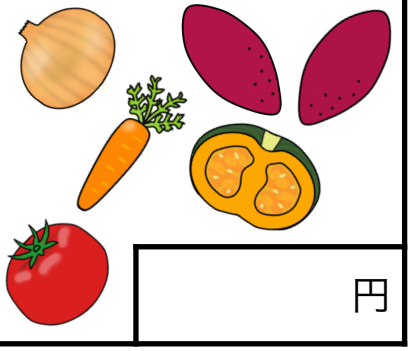

円

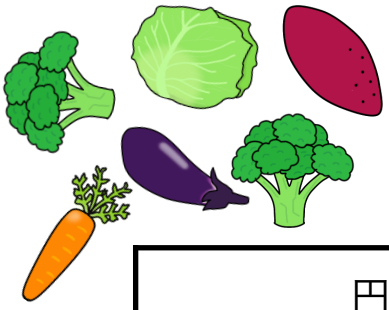

円

アクティビティ＆レクリエーションの情報サイト！ 無料脳トレプリント多数！
https://noikiiki.info