イラストたし算　4

▶各イラストの値段表を見て、各四角の中のイラストの合計金額を書きましょう。

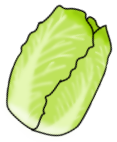	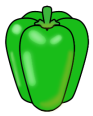	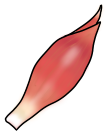	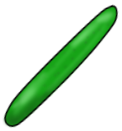	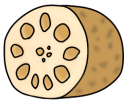	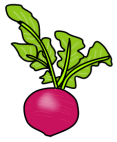	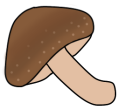	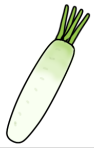
120円	60円	150円	30円	230円	180円	80円	160円

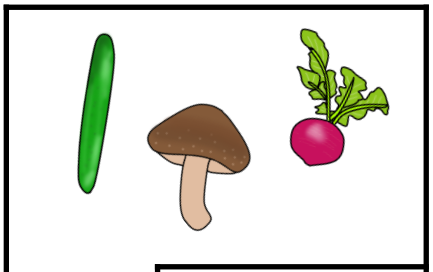
円

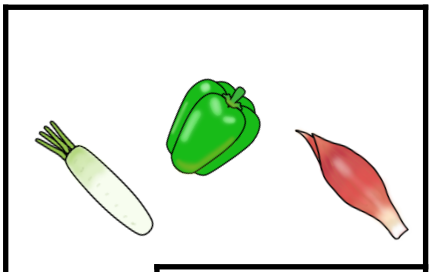
円

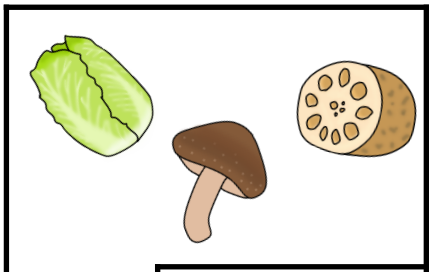
円

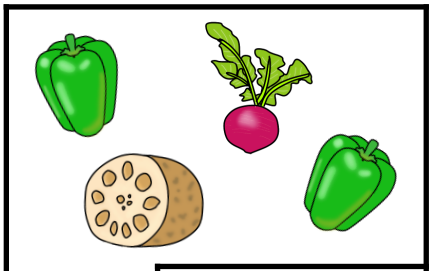
円

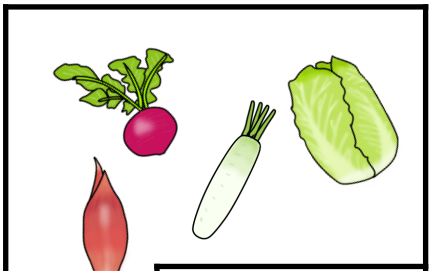
円

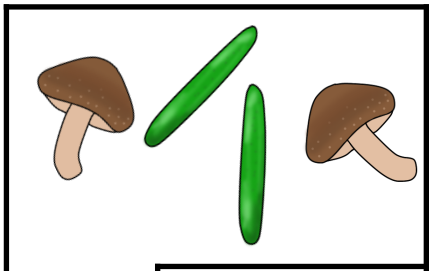
円

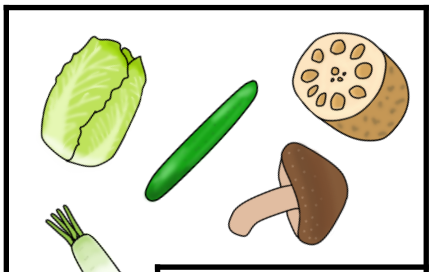
円

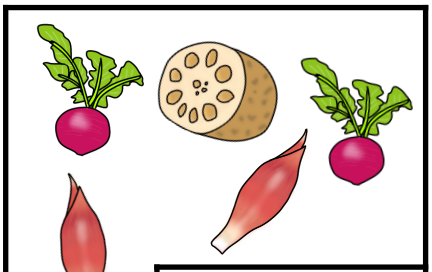
円

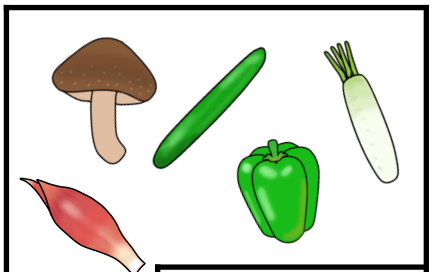
円

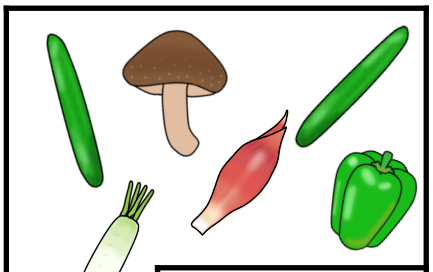
円

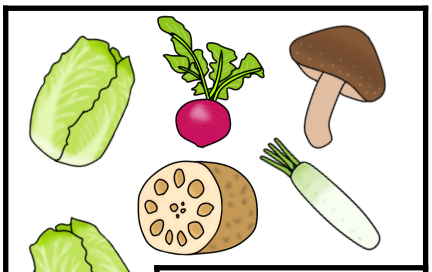
円

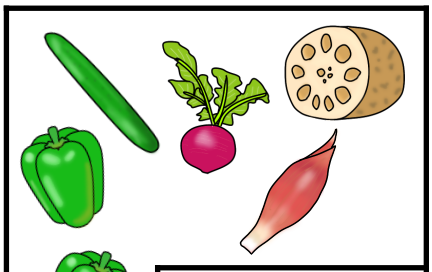
円

アクティビティ＆レクリエーションの情報サイト！ 無料脳トレプリント多数！
https://noikiiki.info